Hampshire Services
HIAS SCHOOL IMPROVEMENT

Animal Survival

Year 1
Assessment Questions

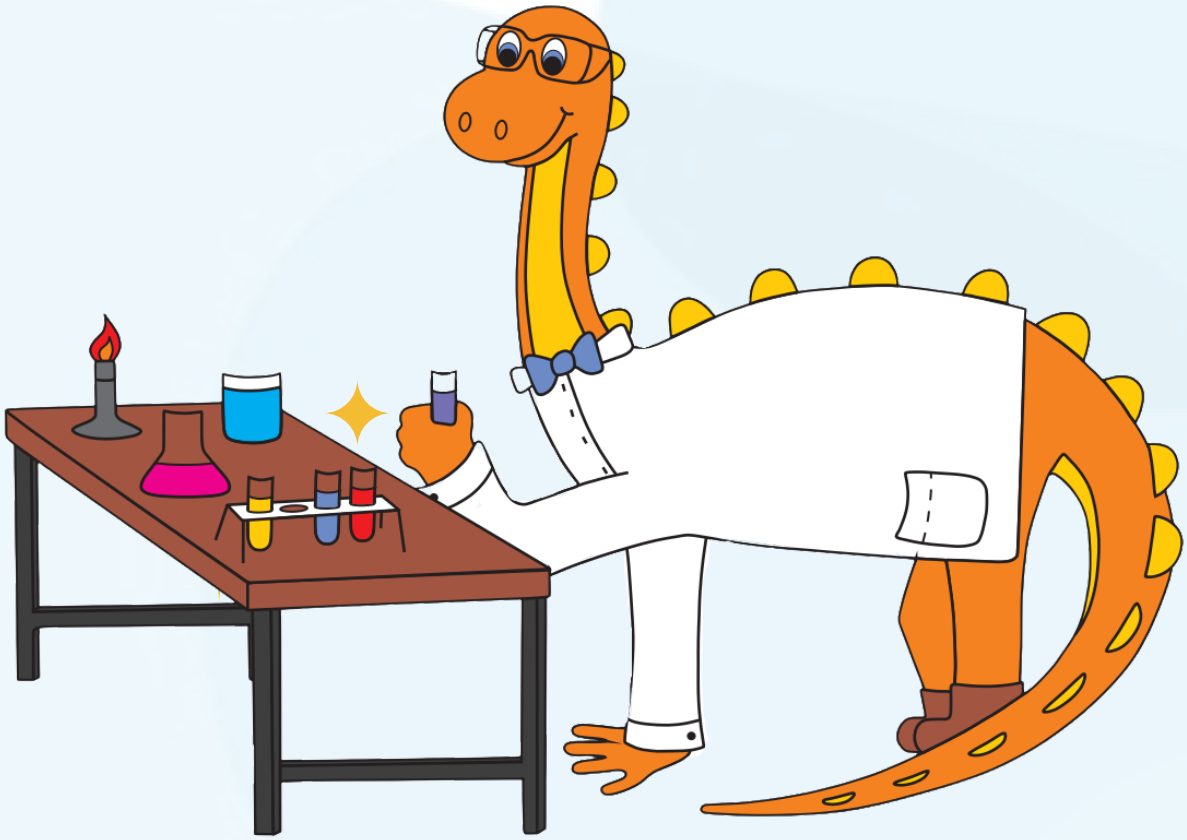

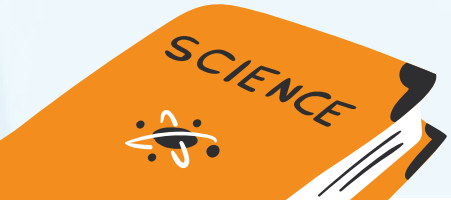

Hampshire County Council

Meet Danny and Dot

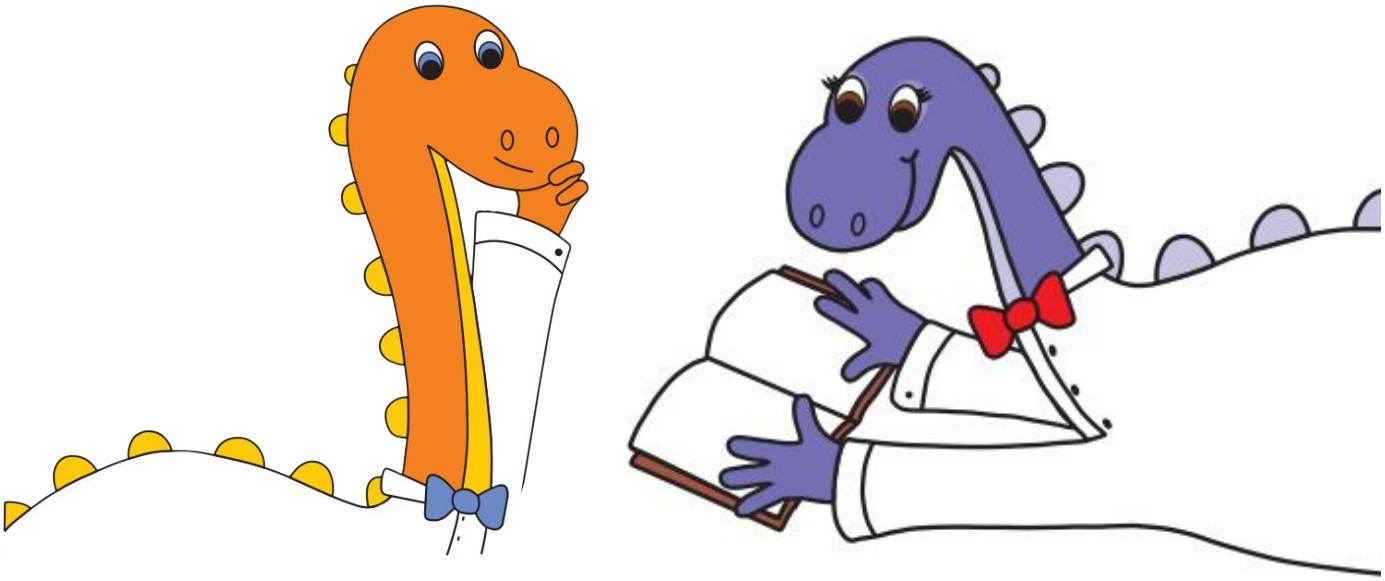

Danny and Dot love science and have enjoyed learning all about how animals survive just like you.

They have some questions for you to find out what you have learned.

Are you ready to help them answer?

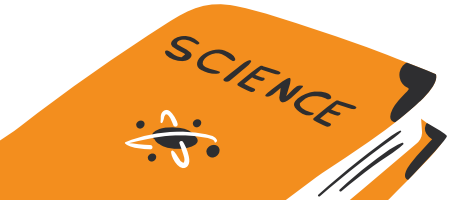

Hampshire Services
HIAS SCHOOL IMPROVEMENT

How do animals survive?

Knowledge block 1- Feeding for survival

Q1.

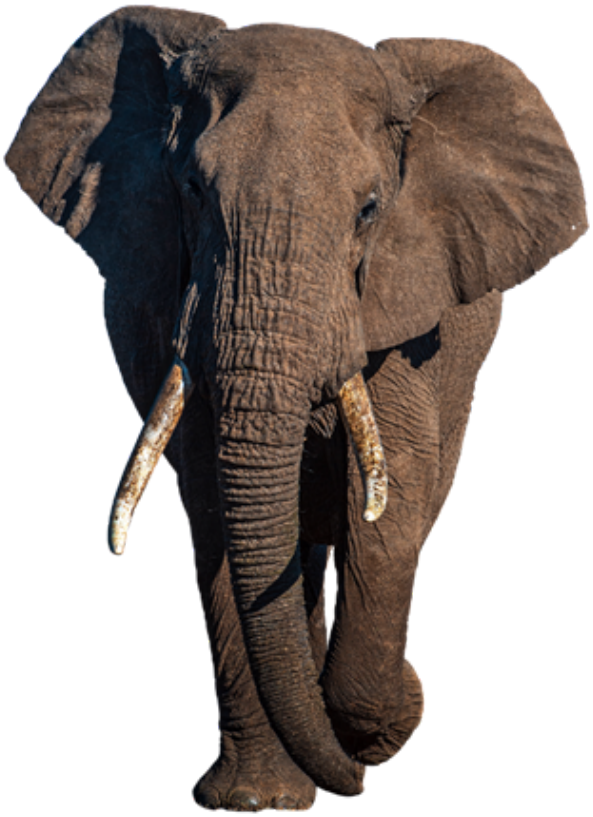

This is an image of a mammal. Mammals _____ .

a . have wings and beaks
b. give birth to live young
c. can breathe underwater

How do animals survive?

Q2. What is the name of an animal that can live on land and in water?

_____

Q3.

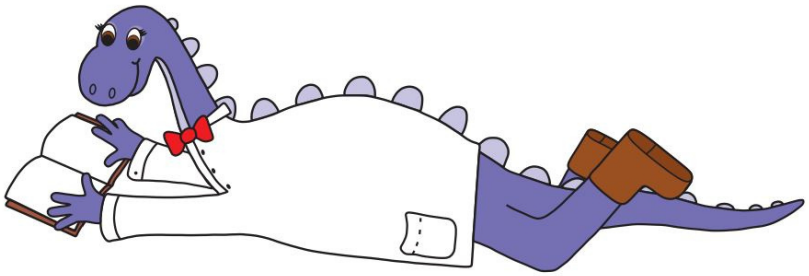

An animal that eats meat is called...?

_____

How do animals survive?

Q4: Danny has these pictures on his desk. Can you help him to sort them into carnivores, omnivores or herbivores? Draw lines to match them to the correct group.

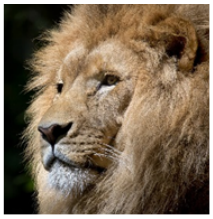

herbivore

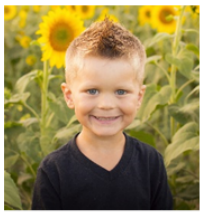

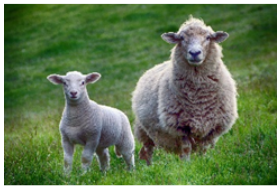

omnivore

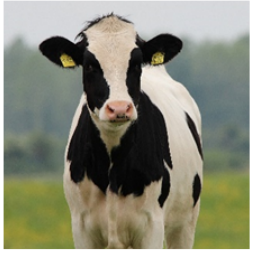

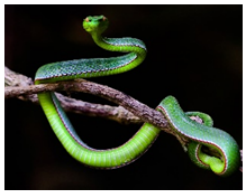

carnivore

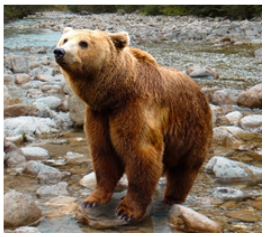

How do animals survive?

Knowledge block 2- Moving for survival

Q1:

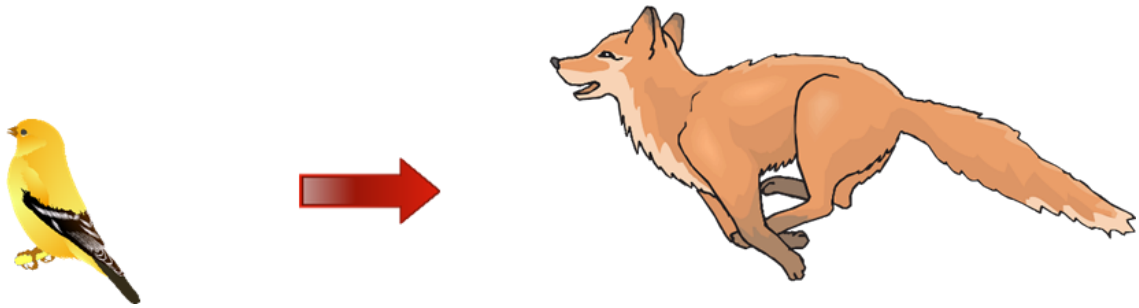

Dot has drawn this diagram of a food chain. Can you add the correct labels from the word bank to complete the diagram?

prey predator mammal bird

Q2. What does the arrow 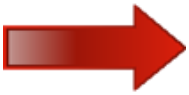 in a food chain mean?

a. eats
b. is eaten by
c. turns into

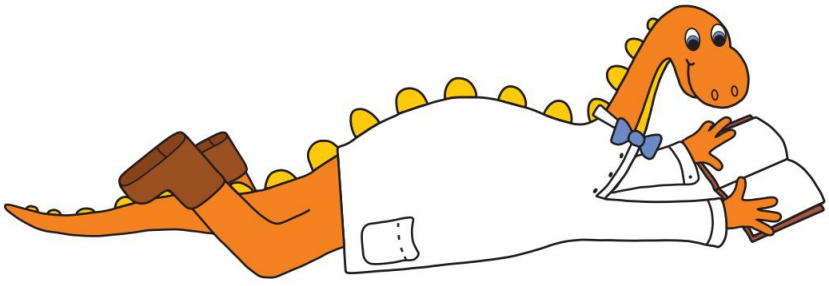

How do animals survive?

Knowledge Block 3- Sensing for survival

Q1.

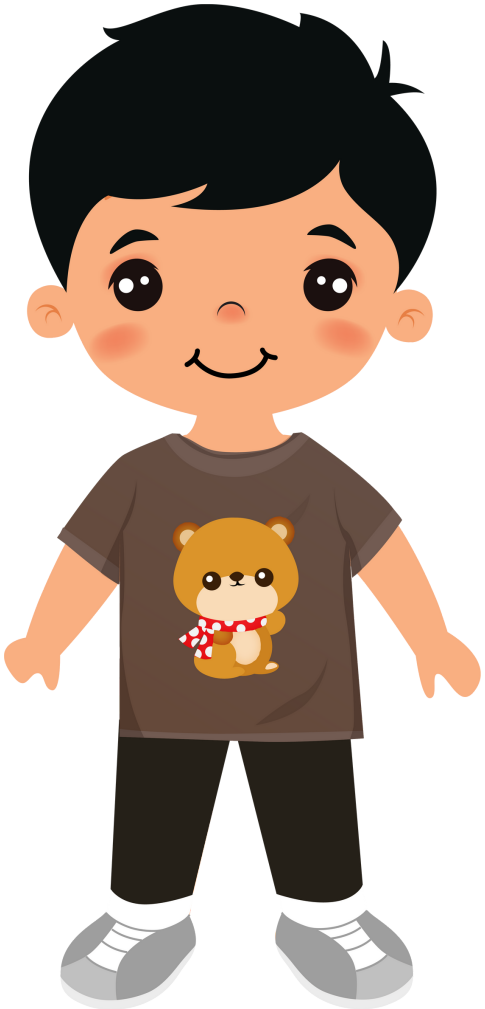

Can you label the senses to the part of the body that uses that sense?

sight	smell	taste	touch	sound